4

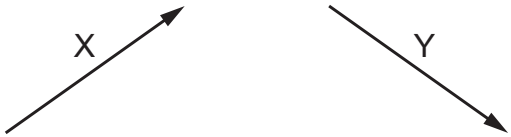

Two vectors, X and Y, are shown.

What are the directions of X + Y and X – Y?

	X + Y	X – Y
A	→	↓
B	→	↑
C	←	↓
D	←	↑