13 Water is added to anhydrous copper(II) sulfate in a test-tube.

The mixture becomes hot.

Which type of reaction and reaction pathway diagram apply to this reaction?

	type of reaction	reaction pathway diagram
A	endothermic	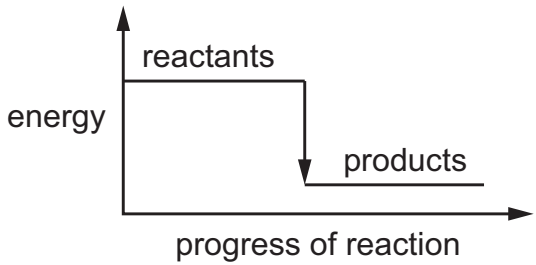
B	endothermic	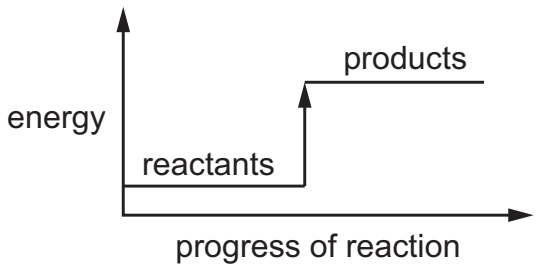
C	exothermic	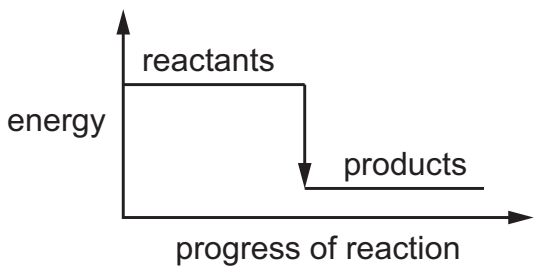
D	exothermic	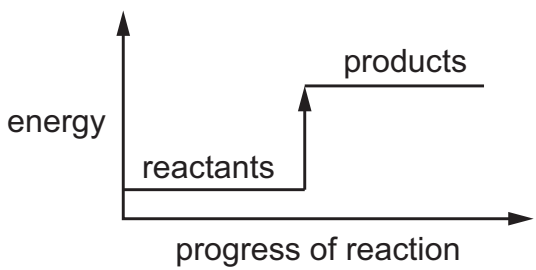